Dibuja la hora en el reloj

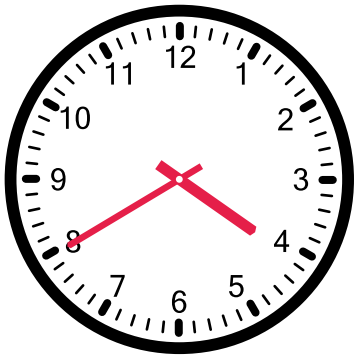

Instrucciones: Dibuja correctamente las manecillas del reloj para que coincidan con la hora que se indica en cada ejercicio, como se muestra en el ejemplo.

4:40

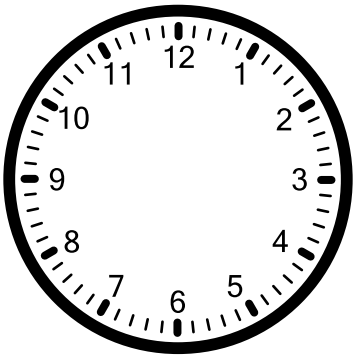

6:20

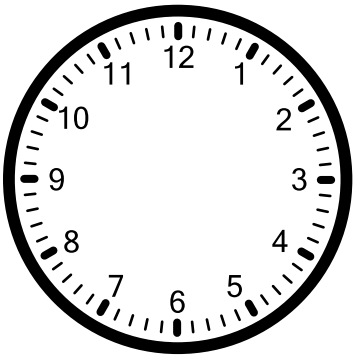

11:25

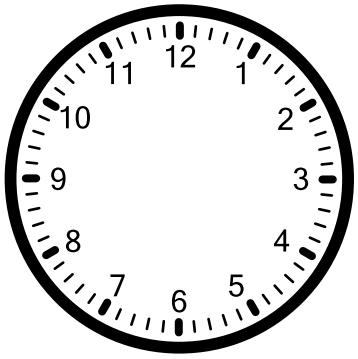

12:50

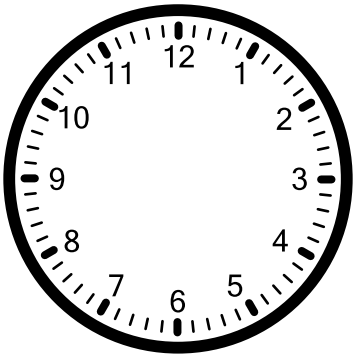

10:10

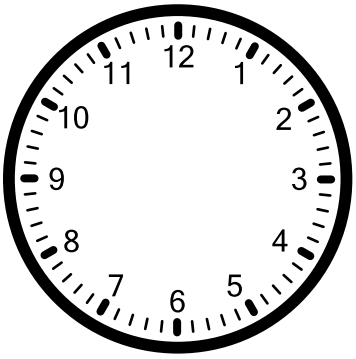

3:05

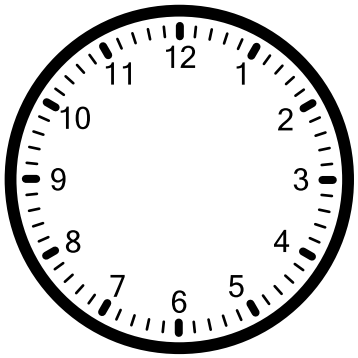

6:15

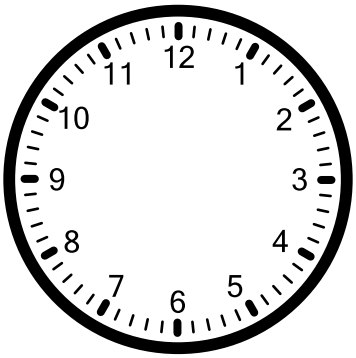

7:00

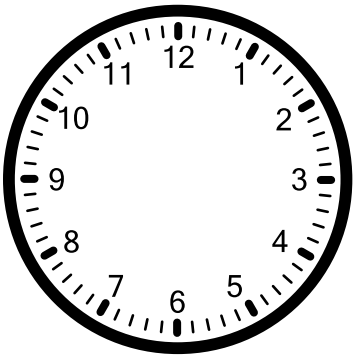

8:30

Imprime este archivo solo si es necesario. Si lo haces, procura utilizar papel reciclado.

Dibuja la hora en el reloj (SOLUCIÓN)

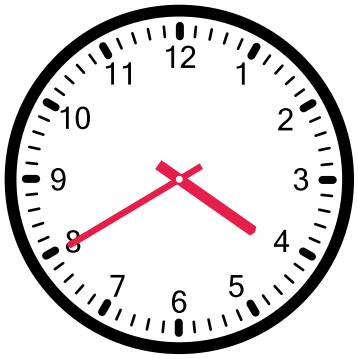

Instrucciones: Dibuja correctamente las manecillas del reloj para que coincidan con la hora que se indica en cada ejercicio, como se muestra en el ejemplo.

4:40

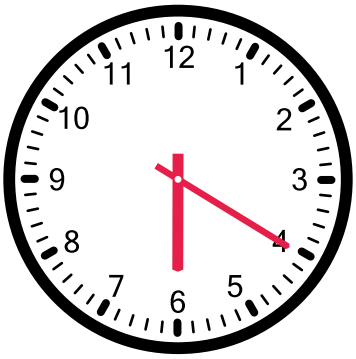

6:20

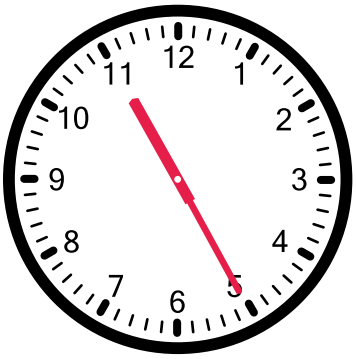

11:25

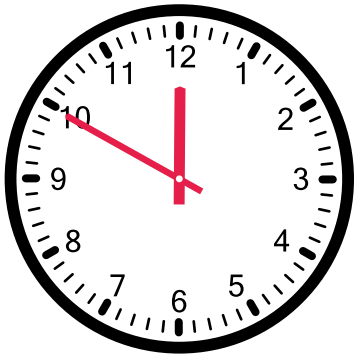

12:50

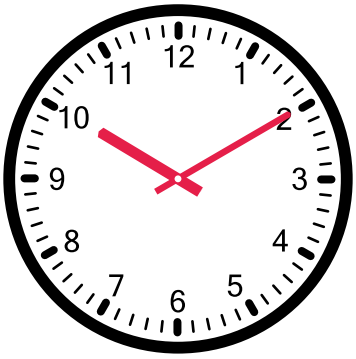

10:10

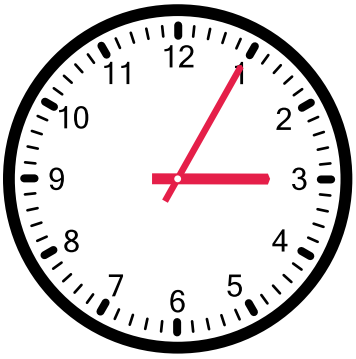

3:05

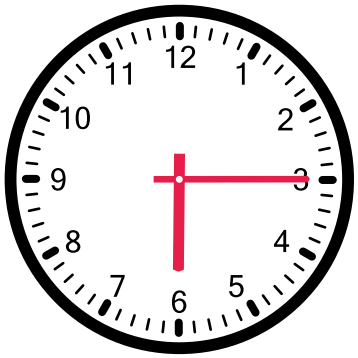

6:15

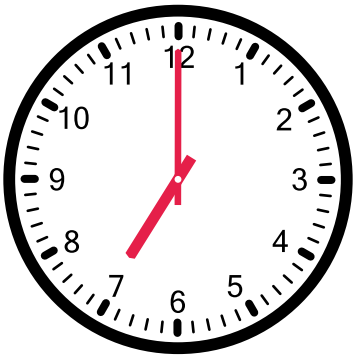

7:00

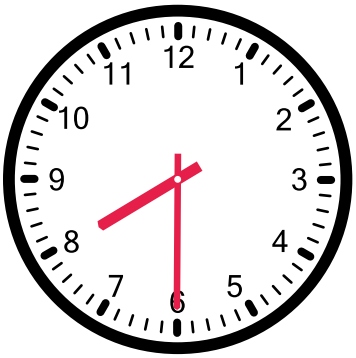

8:30

Imprime este archivo solo si es necesario. Si lo haces, procura utilizar papel reciclado.